Green

1.

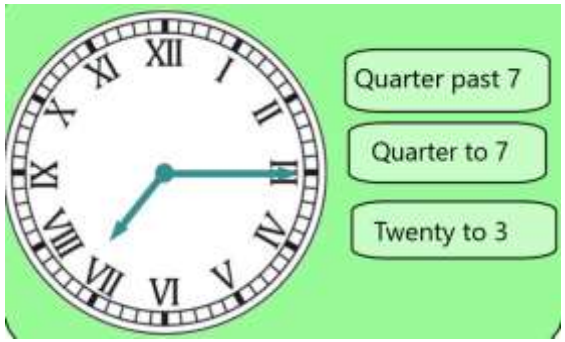

What time is it?

2.

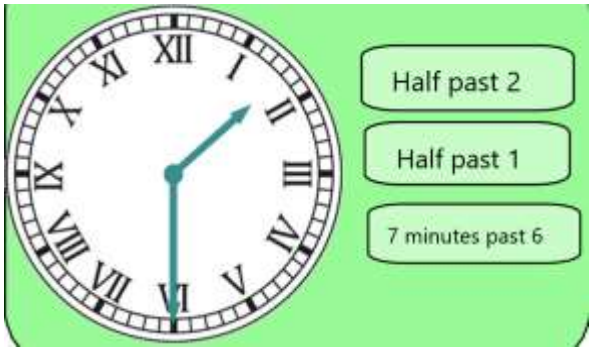

What time is it?

3.

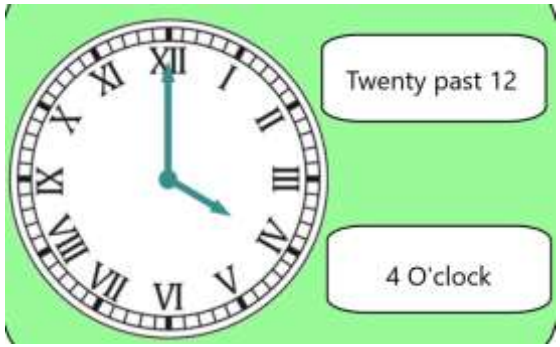

What time is it on the clock. Explain how you know (talk about minute and hour hand)

4.

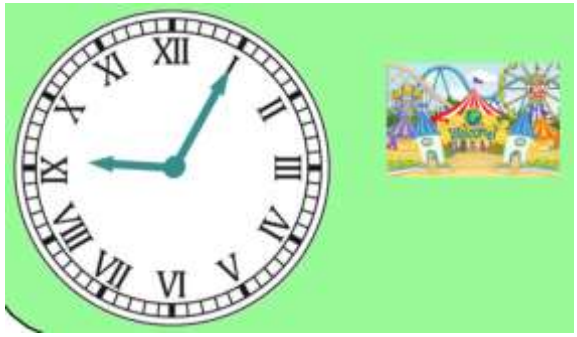

Charlie is visiting the fun fair. This is what time he arrives. 5 minutes later he is on the rollercoaster. What time is it?

5.

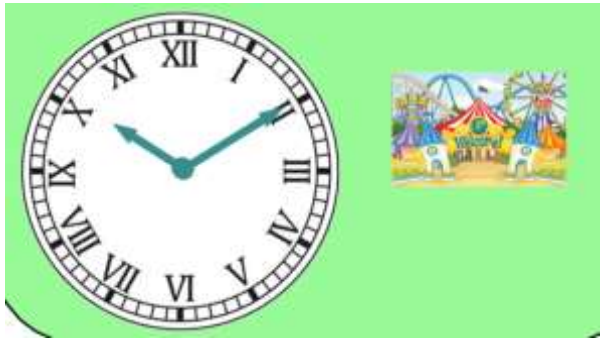

He queues for 10 minutes to go on the Ferris wheel. What time does he get on it?

6.

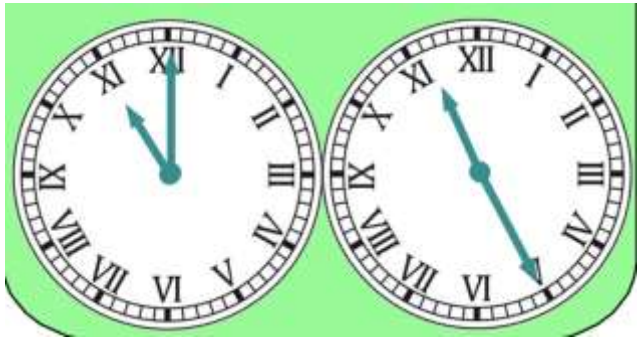

The next ride he goes on is the log flume. He arrives at the time on the first clock and gets to the front at the time on the second clock. How long did he queue for?

Green answers

1. Quarter past 7
2. Half past 1
3. 4 o’clock. I know because the hour hand is pointing at the 4 and the minute hand is pointing at the 12
4. Ten past nine **or** 9:10
5. Twenty past ten **or** 10:20
6. Twenty-five minutes