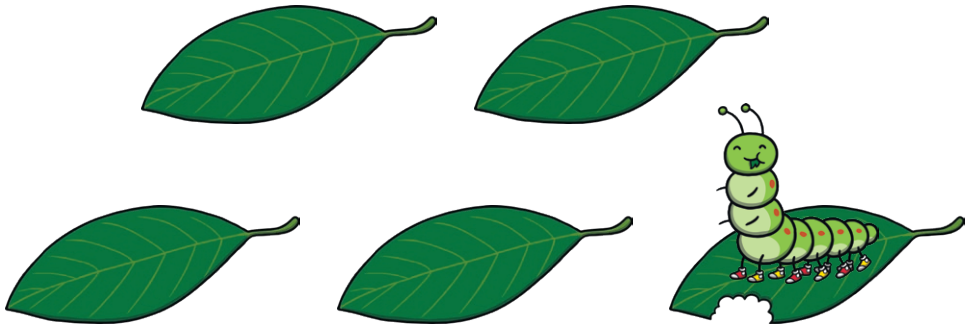

Can you count how many leaves there are altogether?

If the caterpillar eats 1 leaf, how many leaves will be left?

twinkl.com

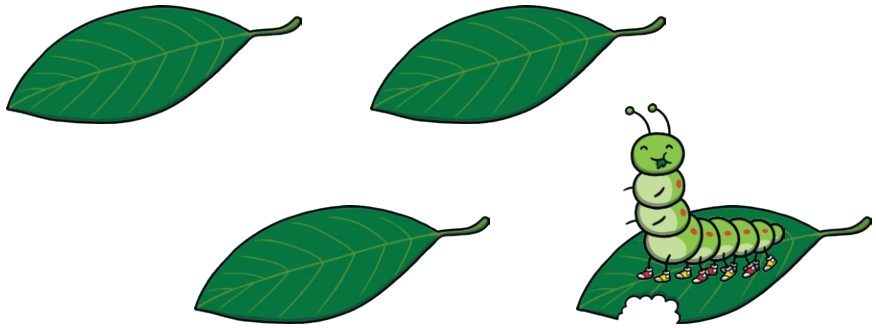

Can you count how many leaves there are altogether?

If the caterpillar eats 1 leaf, how many leaves will be left?

twinkl.com

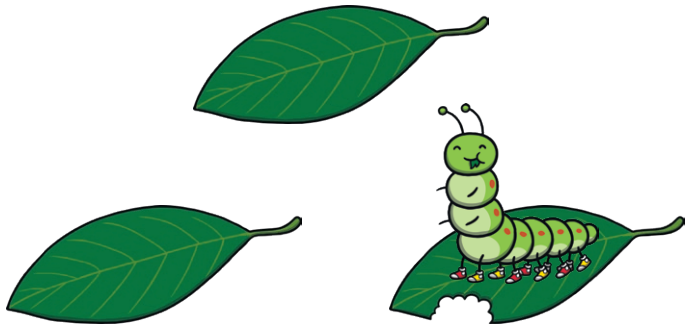

Can you count how many leaves there are altogether?

If the caterpillar eats 1 leaf, how many leaves will be left?

twinkl.com

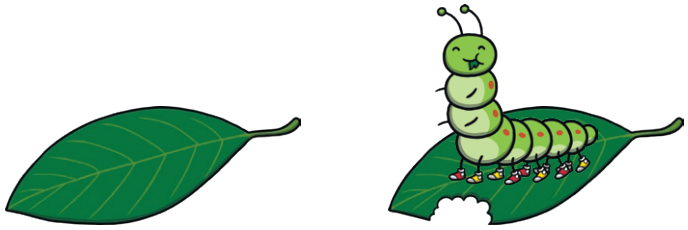

Can you count how many leaves there are altogether?

If the caterpillar eats 1 leaf, how many leaves will be left?

twinkl.com

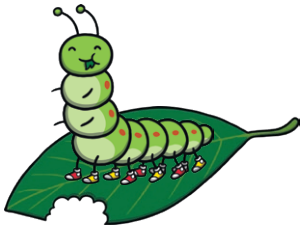

Can you count how many leaves there are altogether?

If the caterpillar eats 1 leaf, how many leaves will be left?

twinkl.com

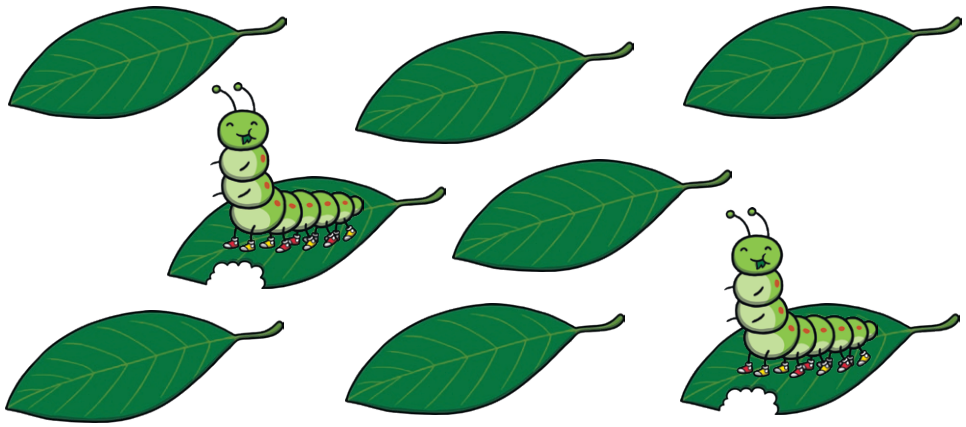

Can you count how many leaves there are altogether?

If the caterpillars eat 2 leaves, how many leaves will be left?

twinkl.com

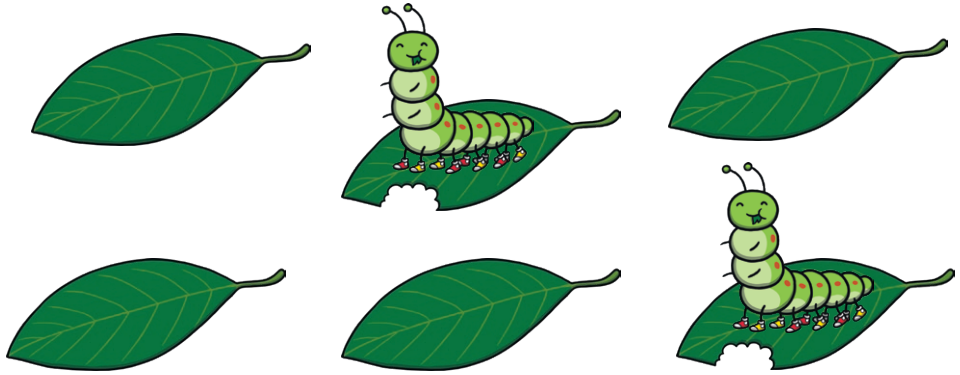

Can you count how many leaves there are altogether?

If the caterpillars eat 2 leaves, how many leaves will be left?

twinkl.com

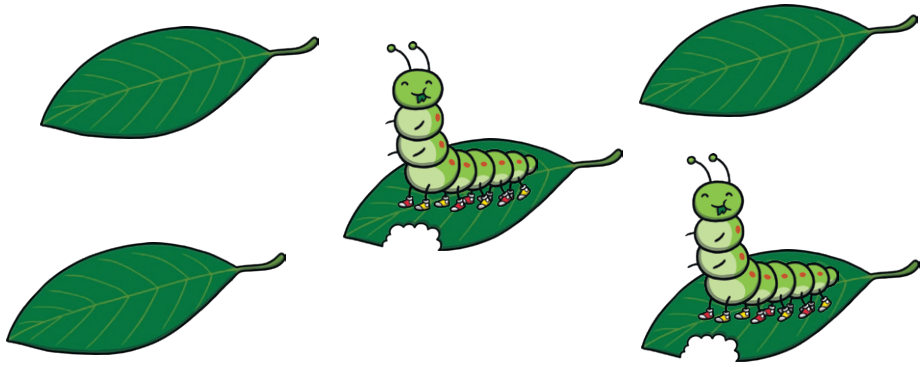

Can you count how many leaves there are altogether?

If the caterpillars eat 2 leaves, how many leaves will be left?

twinkl.com

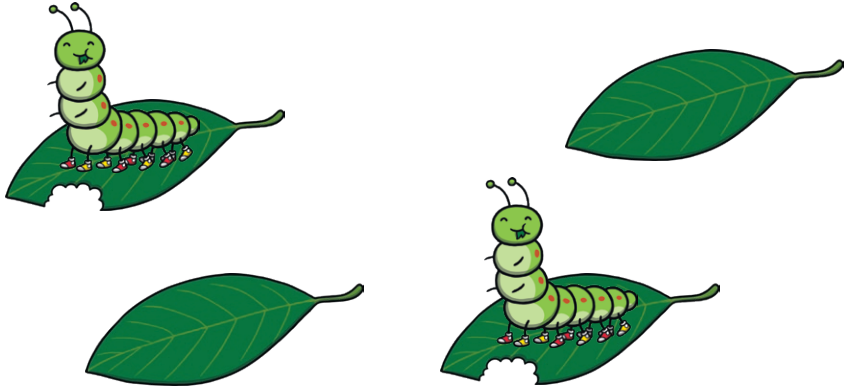

Can you count how many leaves there are altogether?

If the caterpillars eat 2 leaves, how many leaves will be left?

twinkl.com

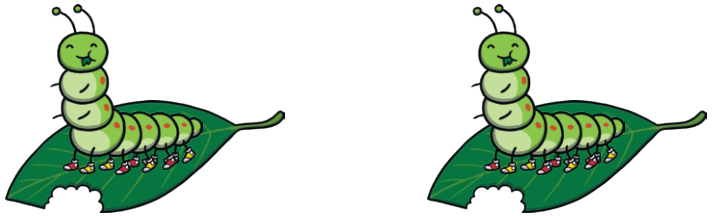

Can you count how many leaves there are altogether?

If the caterpillars eat 2 leaves, how many leaves will be left?

twinkl.com

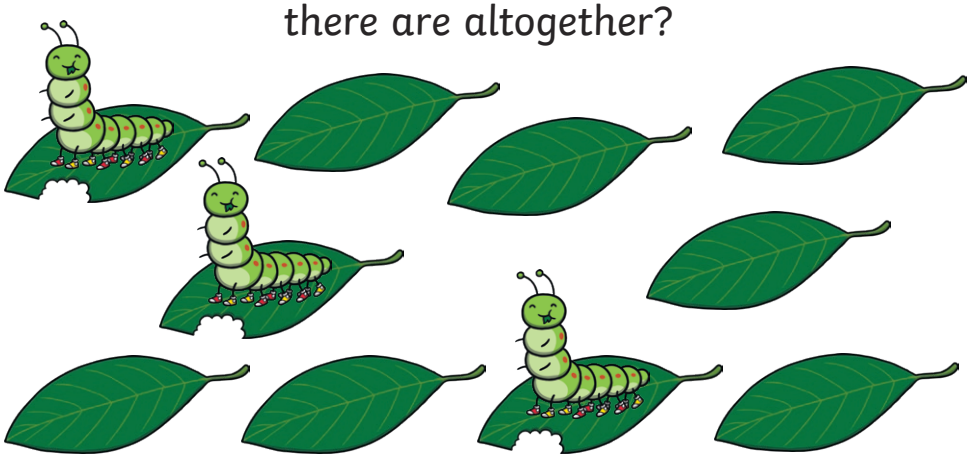

Can you count how many leaves there are altogether?

If the caterpillars eat 3 leaves, how many leaves will be left?

twinkl.com

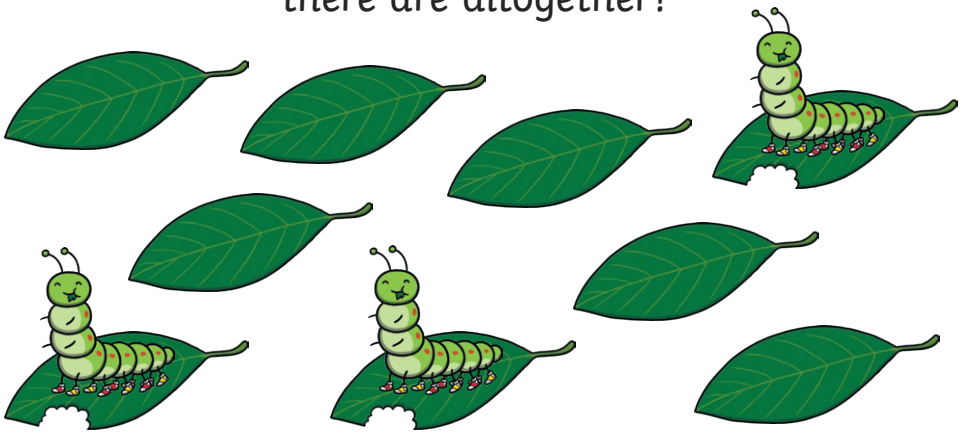

Can you count how many leaves there are altogether?

If the caterpillars eat 3 leaves, how many leaves will be left?

twinkl.com

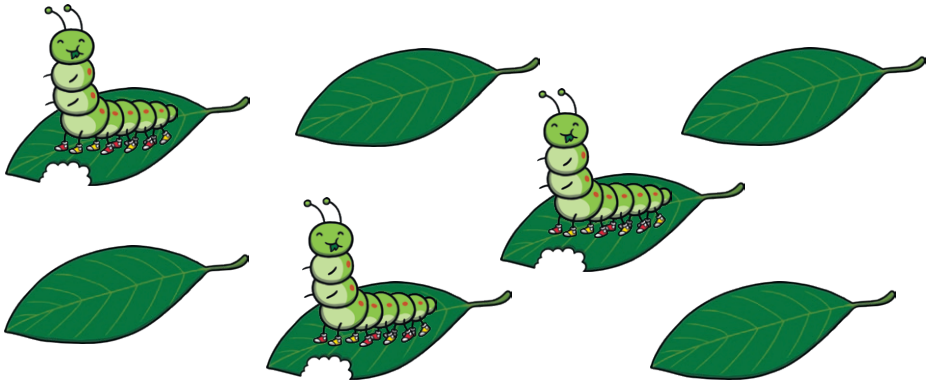

Can you count how many leaves there are altogether?

If the caterpillars eat 3 leaves, how many leaves will be left?

twinkl.com

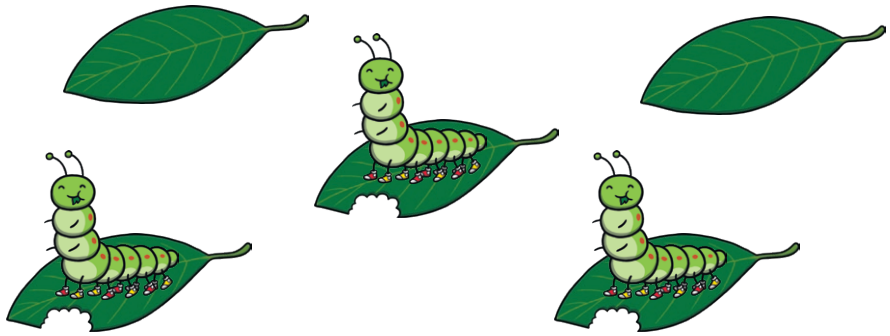

Can you count how many leaves there are altogether?

If the caterpillars eat 3 leaves, how many leaves will be left?

twinkl.com

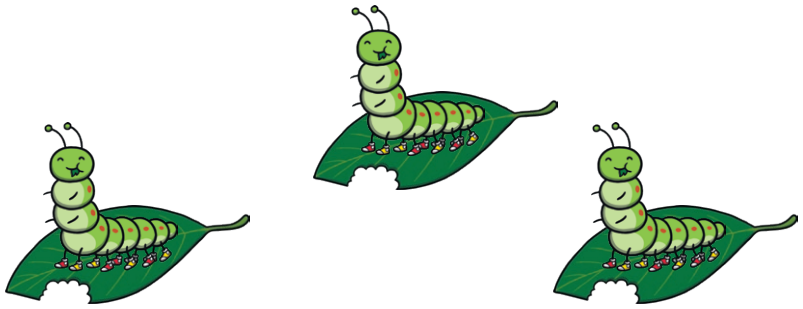

Can you count how many leaves there are altogether?

If the caterpillars eat 3 leaves, how many leaves will be left?

twinkl.com