Write the percentage, fraction and decimal represented by the following:

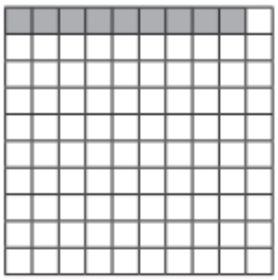

% ——

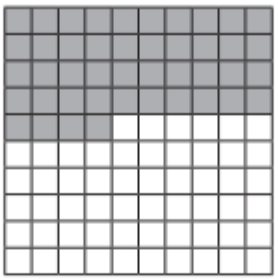

% ——

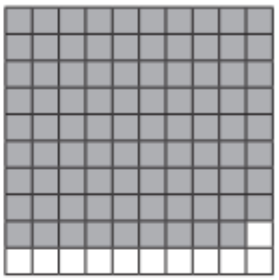

% ——

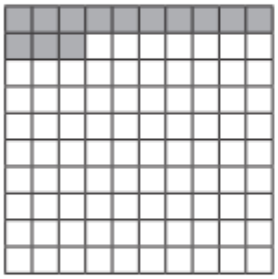

% ——

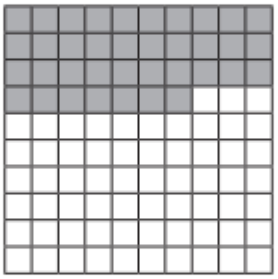

% ——

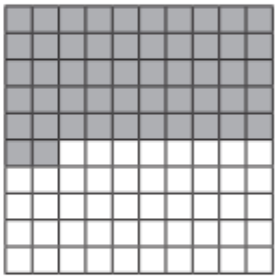

% ——

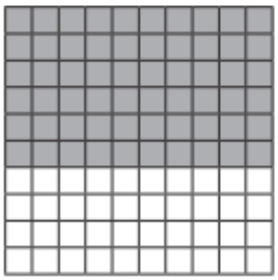

% ——

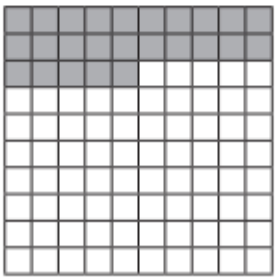

% ——

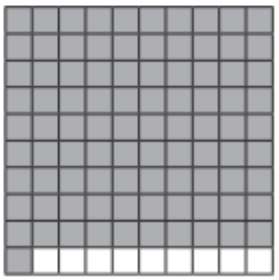

% ——