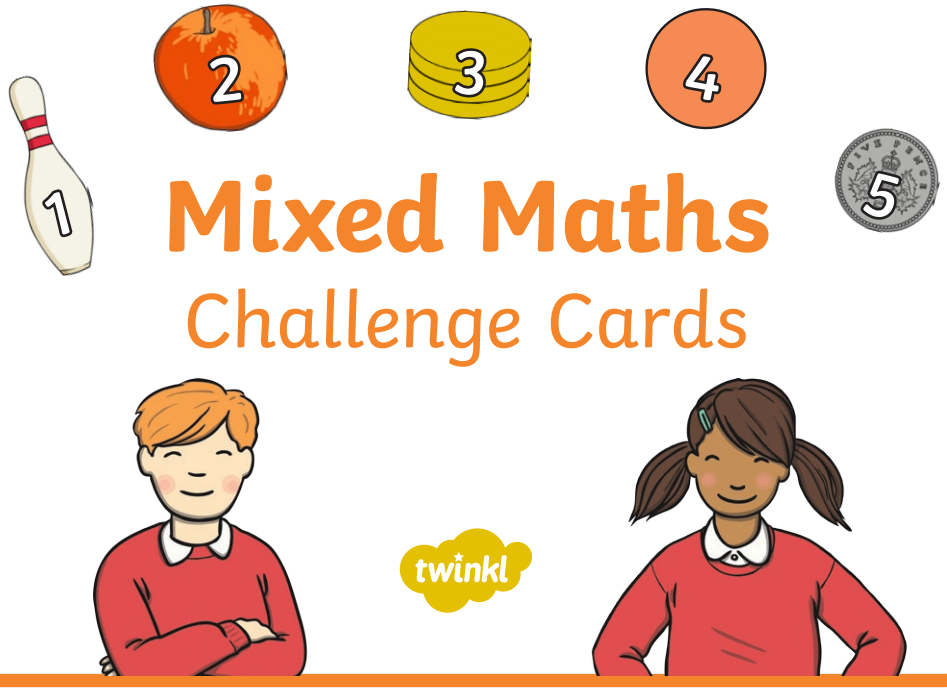
1
2
3
4
5
Mixed Maths
Challenge Cards
twinkl

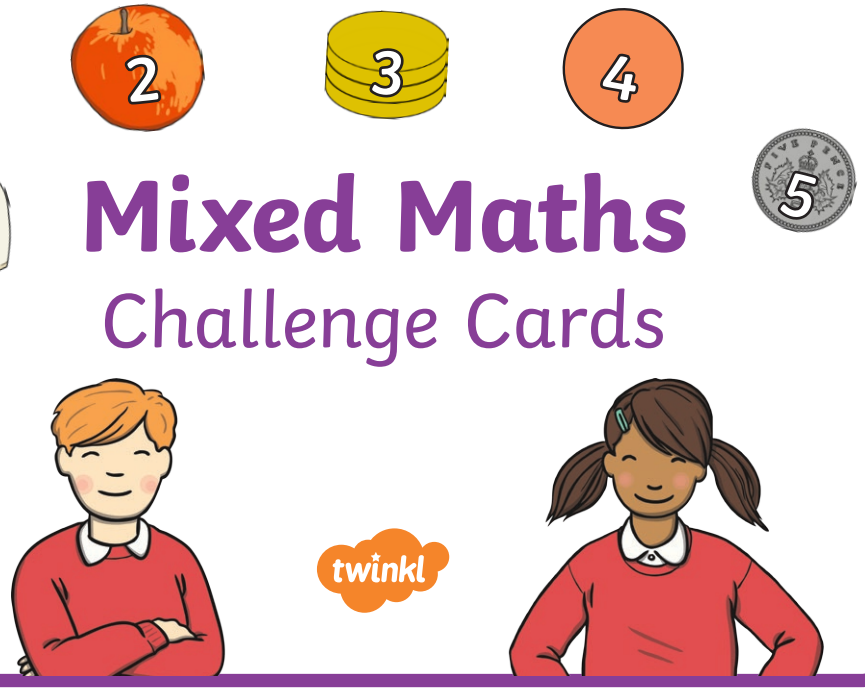
1
2
3
4
5
Mixed Maths
Challenge Cards
twinkl

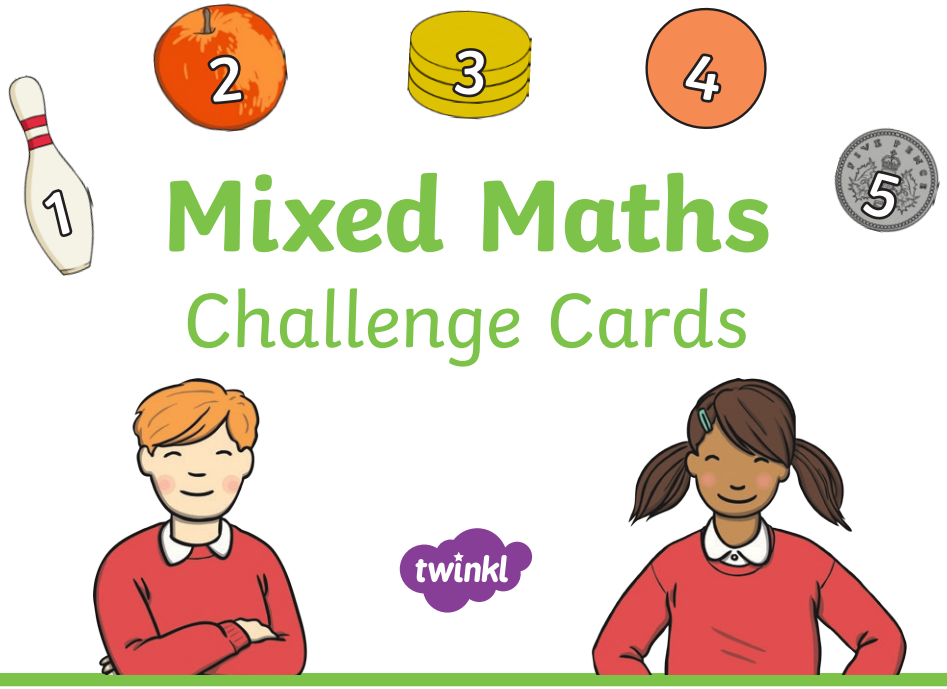
1
2
3
4
5
Mixed Maths
Challenge Cards
twinkl

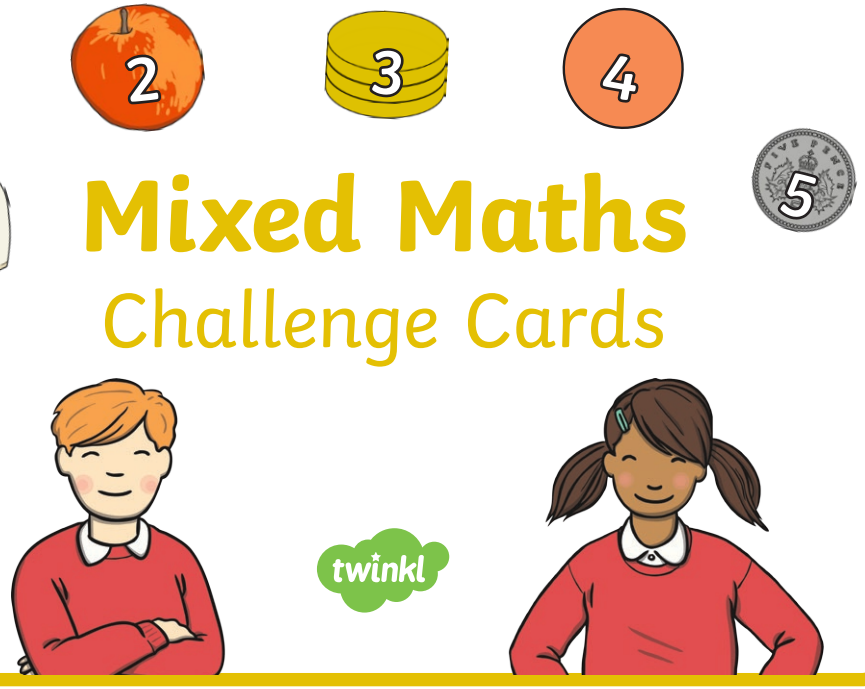
1
2
3
4
5
Mixed Maths
Challenge Cards
twinkl

Six-Pin Bowling Challenge

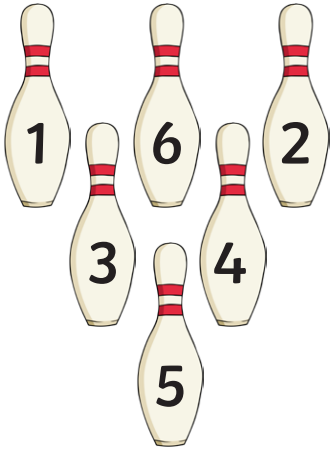

Which pins do you need to knock down to score:

7 points?

5 points?

3 points?

What scores do you get if you knock down the following pins:

1, 4 and 6

3, 6 and 5

twinkl.com

Sweet Shop Challenge

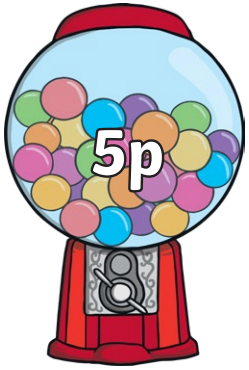

Which coins can you use to pay for one piece of bubblegum?

How many different ways could you pay for a single piece of bubblegum?

What if the bubblegum costs 6 pence each?

twinkl.com

Apples and Pairs Challenge

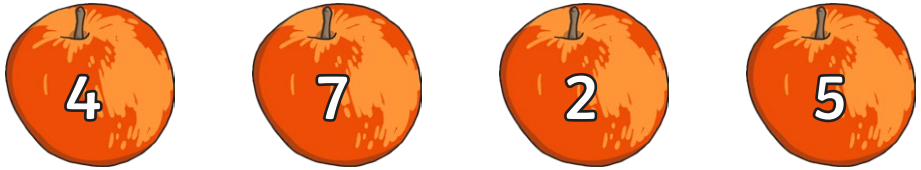

Pick a pair of apples. Write down and add the two numbers together.

Pick a different pair of apples. Write down and add the two numbers together. Keep repeating this to see how many answers you get.

Now take one number from the other. How many different answers can you get?

twinkl.com

Snakes and Ladders Challenge

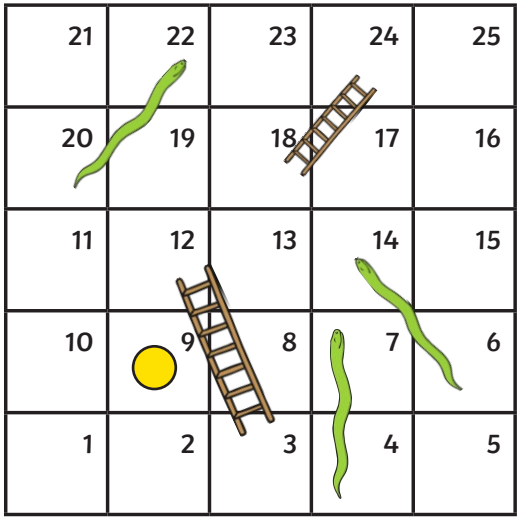

Your counter is on the number 9. You roll a 1 to 6 numbered dice and after two moves you land on the number 18.

Find all the different combinations you could roll.

twinkl.com

Basketball Challenge

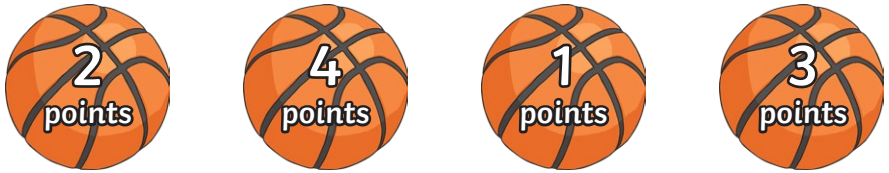

Choose 3 balls and add them together. You can use each ball more than once.

What is the highest score you can get?

Which balls can you add together to score:

7 points?

10 points?

What other scores can you get?

twinkl.com

Crossword Challenge

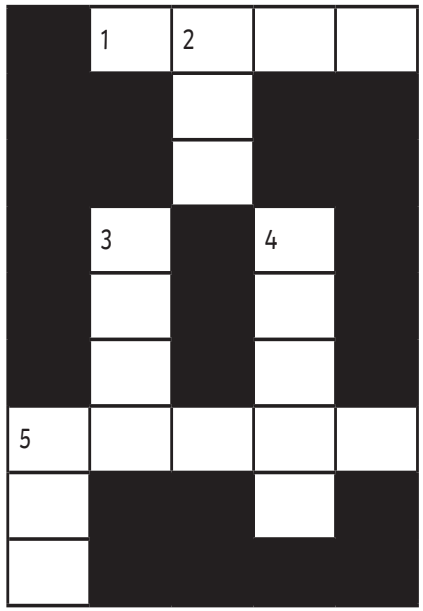

Write down the answers to this crossword in words.

Across

1. 7-5 +2

5. 5+2

Down

2. 9-2-6

3. 3+3-1

twinkl.com

Pirate Treasure Challenge

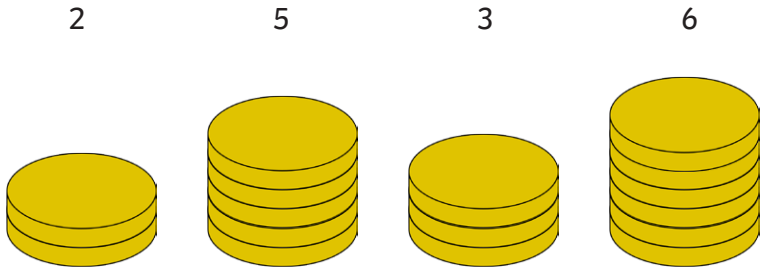

The pirate has gold coins in four piles. He can move one or more coins at a time.

How can he make all the piles the same height in just two moves?

twinkl.com

Train Ride Challenge

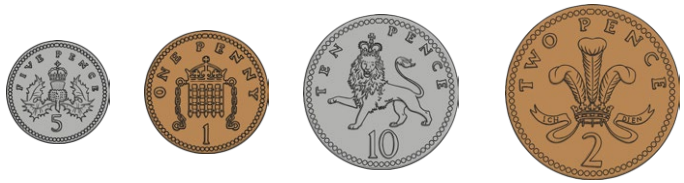

A train ride ticket at the fair costs less than 20p.

How much did the ticket cost if you paid for your ticket with exactly 3 of these coins?

How many different ticket prices can you make?

How many ways could you do it?

twinkl.com

Sum Counters Challenge

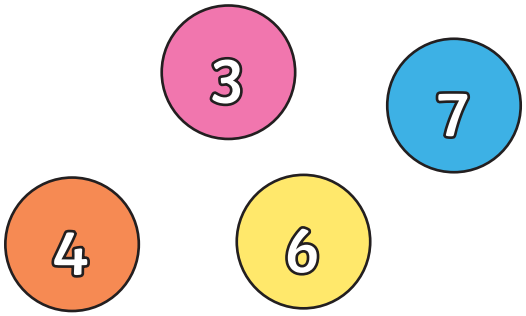

Use these number counters to make these totals:

- 9
- 10
- 11
- 12
- 13
- 14
- 15
- 16

What other totals can you make from these numbers?

twinkl.com

Counting Eggs Challenge

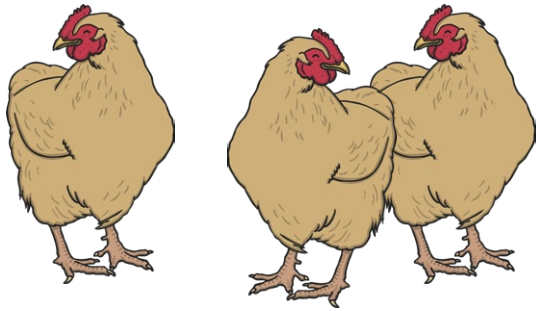

Three hens laid 19 eggs in total.

Each hen laid an odd number of eggs. How many eggs did each hen lay?

Find different ways the hens could have done this.

twinkl.com

Counting Eggs Challenge

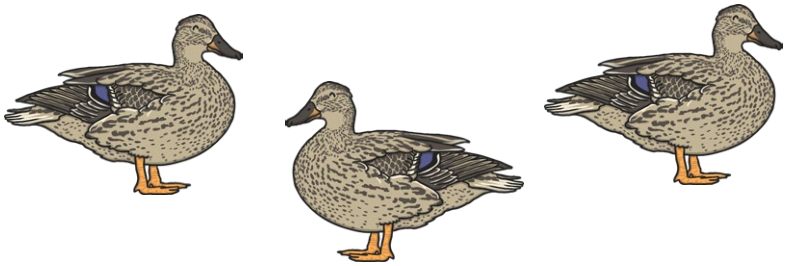

Three ducks laid 16 eggs in total.

Each duck laid an even number of eggs. How many eggs did each duck lay?

Find different ways the ducks could have done this.

twinkl.com

Number Line Challenge

Complete the number lines so that each line adds up to 20.

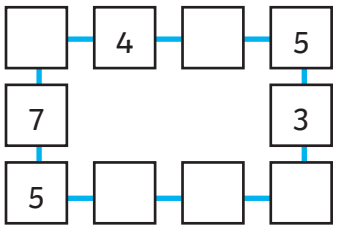

Complete the number lines so that each line adds up to 14.

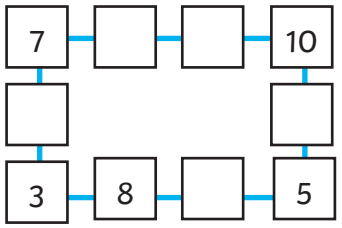

Create your own puzzle like these and ask a friend to complete it.

twinkl.com

Spot the Odd One Out Challenge

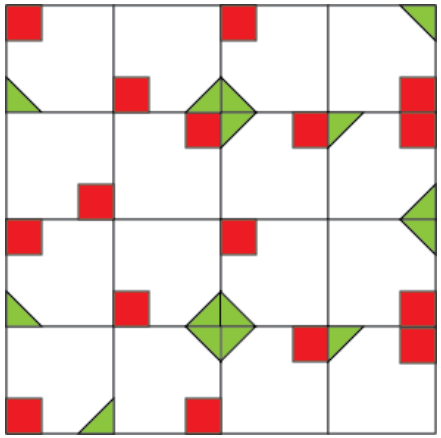

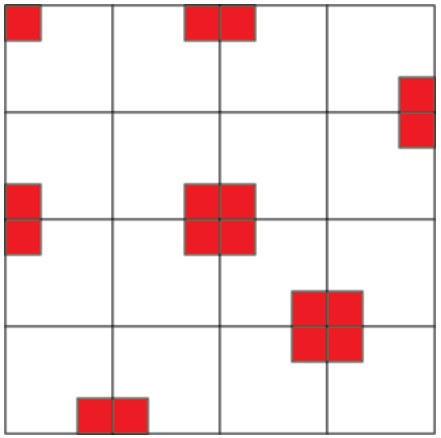

Which square is different to all the others in the grid below?

twinkl.com

Line of Symmetry Challenge

You will need:

- 3 different coloured pencils
- squared paper

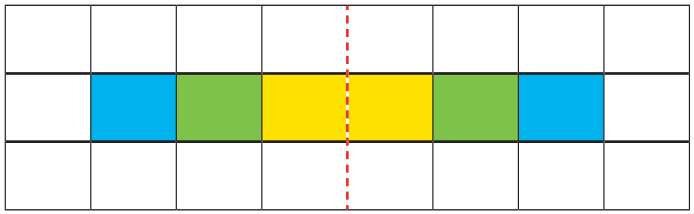

How many different symmetrical patterns can you make by colouring 6 squares in a line. Only use 3 different colours. Use each colour pencil to colour in 2 squares.

twinkl.com

Number Card Totals Challenge

Choose 3 cards with a total of 12. This can be done in 10 different ways. See if you can record all 10 ways.

Choose 4 cards with a total of 12. How many ways can this be done?

Choose 5 cards with a total of 12. How many ways can this be done?

0	1	2	3	4	5	6	7	8	9	10

twinkl.com

Mouse Maze Challenge

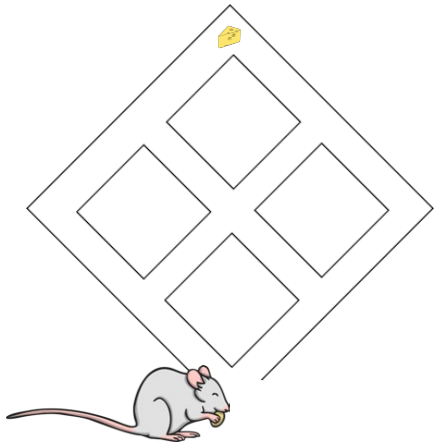

The mouse found the cheese by going: right, left, right, left.

Help direct the mouse to the cheese in five other ways. The mouse will always go upwards.

twinkl.com

Toy Shop Challenge

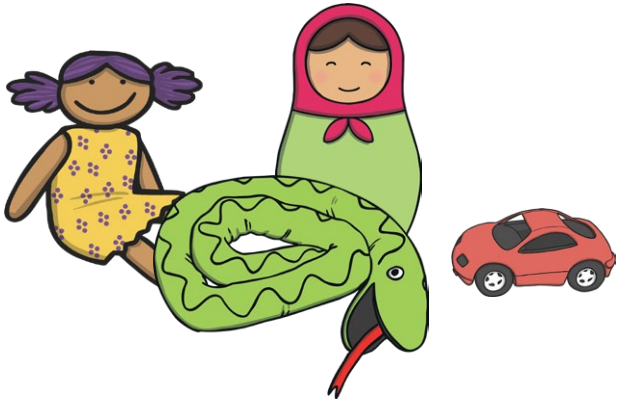

The toys in this toy shop are 50 pence each. Using only silver coins, how many different ways can you pay exactly 50p?

What if the toys cost 45p?

twinkl.com

Teacups Challenge

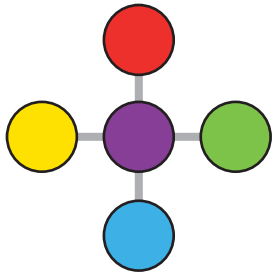

Arrange 5 plates as shown here.

Use 15 counters to make each line of plates add up to 9.

Do it again but this time make each line add up to 10.

twinkl.com

Bubble Tank Challenge

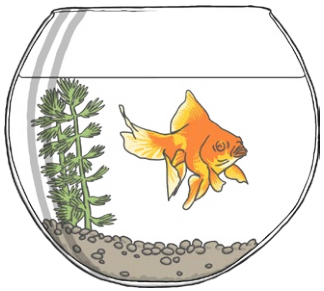

Some fish blew 3 bubbles. Some blew 4 bubbles. Altogether the fish blew 19 bubbles.

How many fish blew 3 bubbles?

What if the fish blew 25 bubbles?

Find two different answers.

twinkl.com

Solving Shapes Challenge

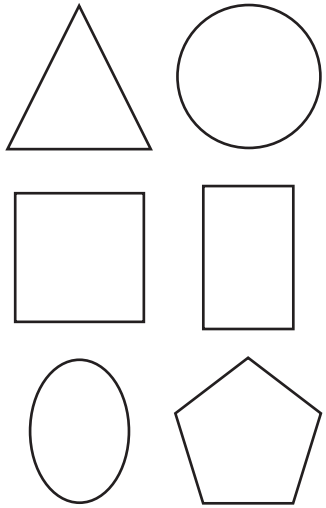

Using the clues below find out what colour each of these shapes are.

Blue is not next to pink.
Green is between grey and pink.
Red is not a square.
Green is on the right of white.

twinkl.com

High Score Challenge

You have these six numbers.

2	1	2	2	1	1

Make the biggest number possible by using these signs:

+, x and =

Here are some examples:

2x1=2

2+2+2=6

2+1+1+1+2+2=9

Can you beat these scores?

Now try making the biggest number you can by using three 2s and three 3s.

twinkl.com

Birthday Challenge

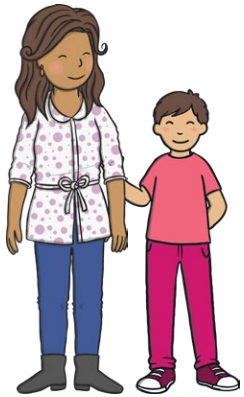

It is Jack's birthday. He asked his mother how old she is. She tells Jack she is 35. If we double Jack's age and add 5 we get the answer 35. How old is Jack?

How olf was Jack's mother when Jack was born?

What number do you get if you add Jack's age to his mother's age?

Make up more problems like this. Try and use some of these words:

double **halve** **add** **subtract**

twinkl.com

Decorating Doughnuts Challenge

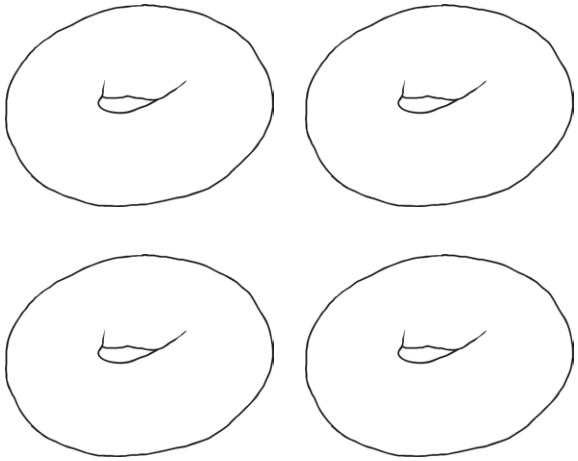

Use two colour pencils to decorate these four doughnuts. How many different ways can you colour the four doughnuts?

twinkl.com

Toy Shop Wheel Challenge

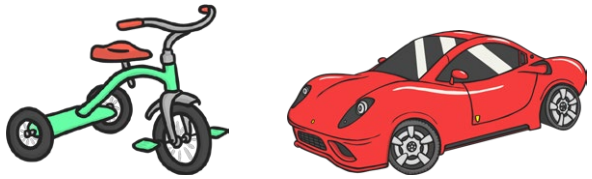

This toy shop sells race cars and tricycles. Race cars have 4 wheels and tricycles have 3 wheels.

You counted all the wheels in the toy shop and got the total of 45 wheels.

How many race cars are there in the shop?

How many tricycles are there?

twinkl.com

Add up to 5 Challenge

Write a list of all the whole numbers you can think of that when the digits are added together you get 5.

Here is an example:

32

Write the numbers in numerical order.

twinkl.com

Spotting Shapes

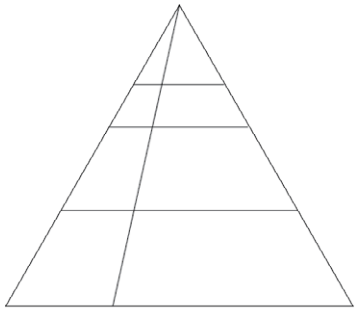

How many triangles can you count?

Draw your own diagram and count the shapes.

How many can be found?

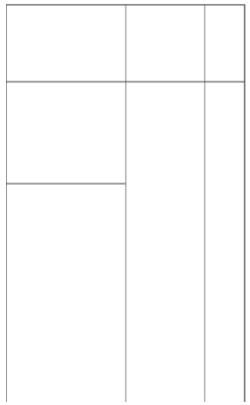

How many rectangles can you count?

twinkl.com

Answers

Six Pin Bowling Challenge
- 3+4, 6+1, 5+2
- 3+2 4+1
- 2+1
- 11
- 14

Sweet Shop Challenge
- 5p, 2p, 1p
- 4
- 5

Apples and Pairs Challenge
- 6
- 5

Snakes and Ladders Challenge
6+6

Basketball Challenge
- 12
- 2+4+1, 2+2+3
- 4+4+2

Crossword Challenge
Across

1) four

5) seven

Down

2) one

3) five

4) three

5) six

Pirate Treasure Challenge
Move 2 coins from the 4th pile to the 1st. Then move 1 coin from the 2nd pile to the 3rd pile. Each pile should now have 4 coins.

Train Ride Challenge
- 17p
- 4

Sum Counters Challenge
- 6+3=9, 6+4=10, 7+4=11, 6+6=12, 7+6=13, 7+7=14, 6+6+3 =15
- 7, 18, 21, 20

Counting Eggs Challenge
- 7+9+3
- 5+5+9, 13+5+1, 9+9+1, 15+3+1, 11+5+3, 7+7+5

Counting Eggs Challenge
6+6+4

4+4+8, 10+2+4, 8+6+2

Number Line Challenge
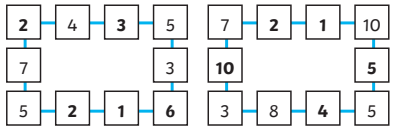

Spot the Odd One Out Challenge
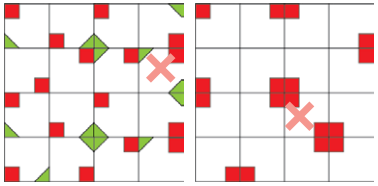

Line of Symmetry Challenge
3

Number Card Totals Challenge
- 10+2+0, 9+1+2, 8+3+1, 7+4+1, 6+5+1, 5+4+3, 6+4+2, 7+3+2, 7+5+0, 8+5+0
- 6+5+1+0, 7+4+1+0, 8+3+1+0, 3+2+1+6, 2+1+4+5
- 3+2+1+6+0, 2+1+4+5+0

Mouse Maze Challenge
1. left, right, right, left.
2. left, left, right, right.
3. left, right, left, right.
4. right, right, left, left.
5. right, left, left, right.

Toy Shop Challenge
- 12
- 10

Teacups Challenge
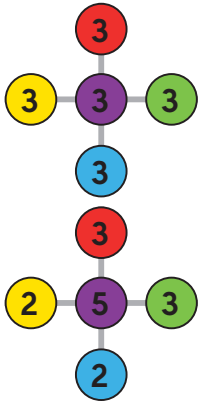

Bubble Tank Challenge
- 5, 1
- 9, 7

Solving Shapes Challenge
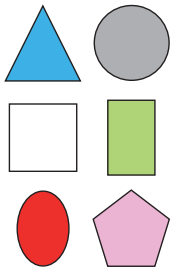

High Score Challenge
- 2x2x2+1+1+1 = 11
- 3x3x3x2x2x2 = 216

Birthday Challenge
- 15
- 20
- 50

Decorating Doughnuts Challenge
3

Toy Shop Wheel Challenge
- 6
- 7

Add up to 5 Challenge
14, 23, 32, 41, 50

Spotting Shapes
- 9
- 14